True or false?

Decide whether these statements are true or false and then tell us why! You could show your working out to prove whether it is true or false.

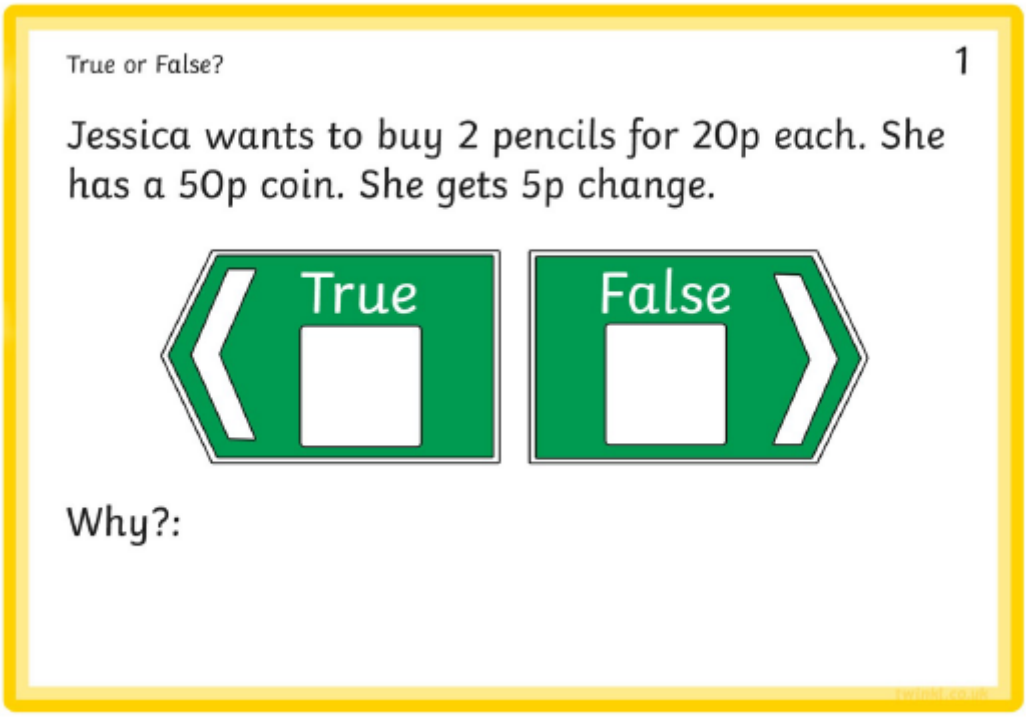

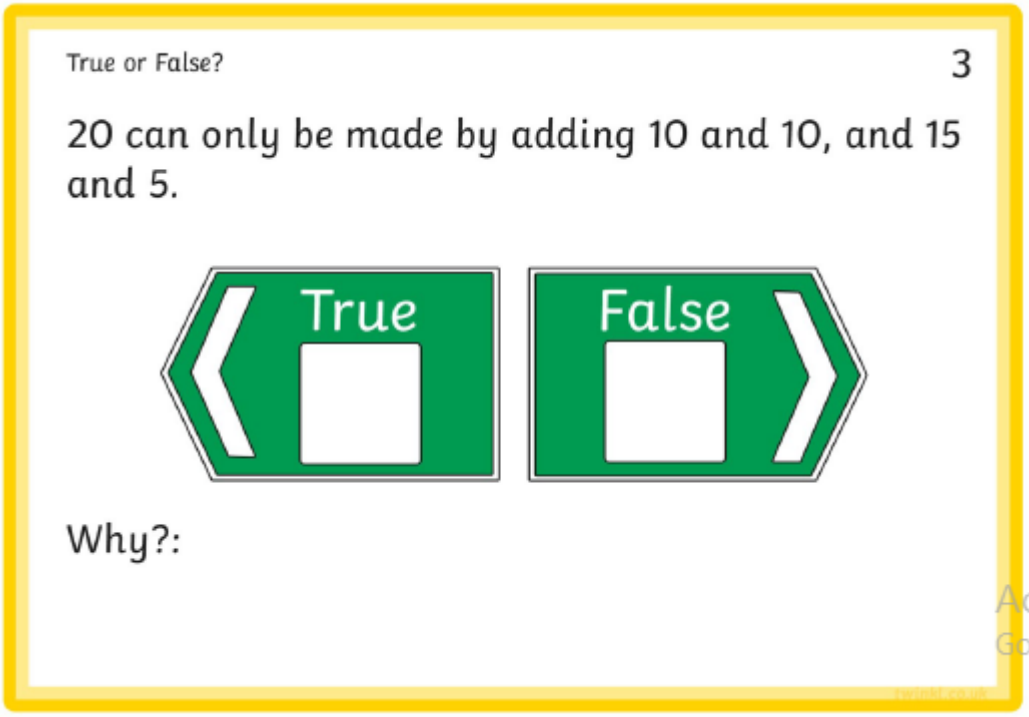

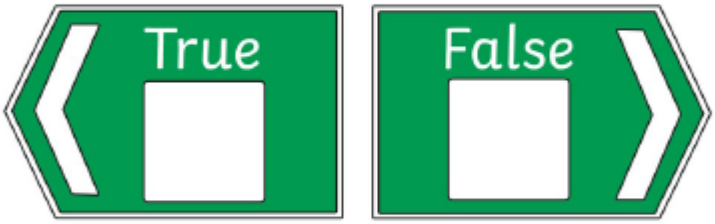

True or False? 10

I think of a number and add 12 to it. My answer is 26. I started with 15.

Why?:

twinkl.co.uk

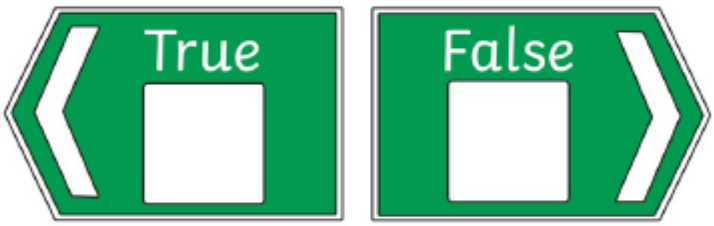

True or False? 11

Adding three odd numbers will always make an odd number.

Why?:

twinkl.co.uk