Write the correct analogue time underneath each clock. The first one has been done for you.

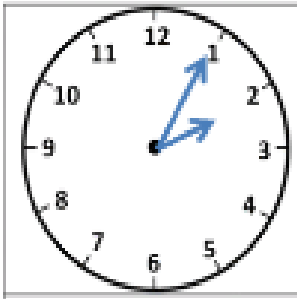	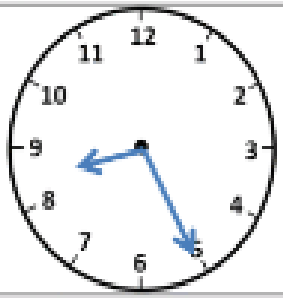	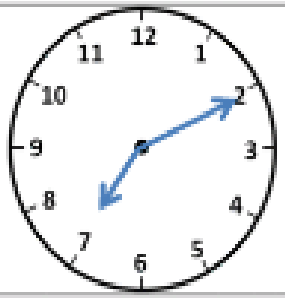	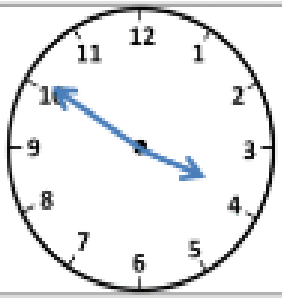
5 past 2	past	past	to
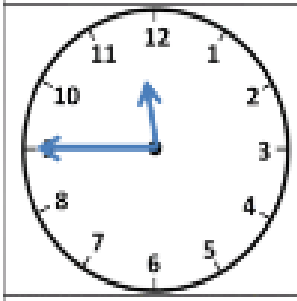	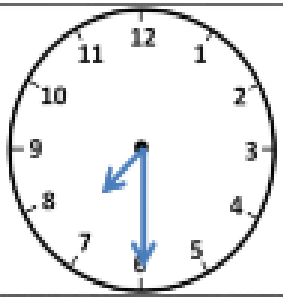	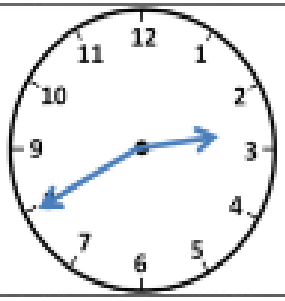	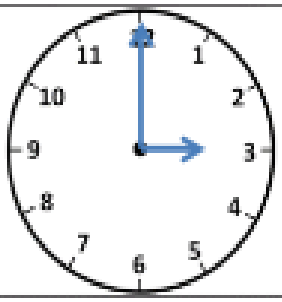
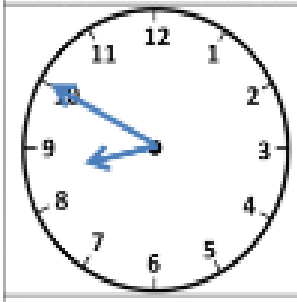	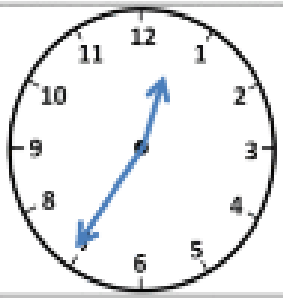	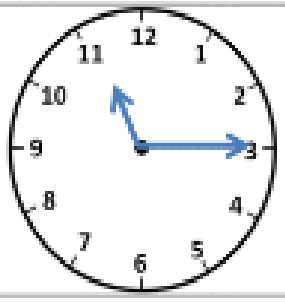	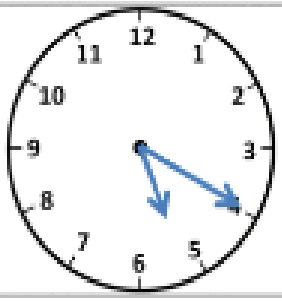
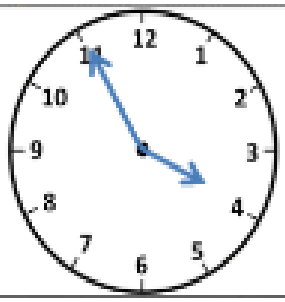	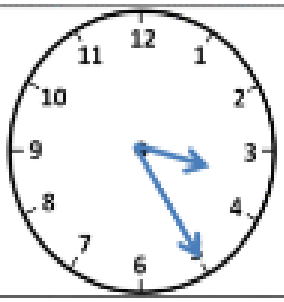	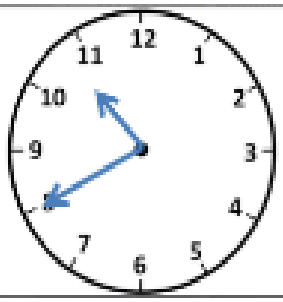	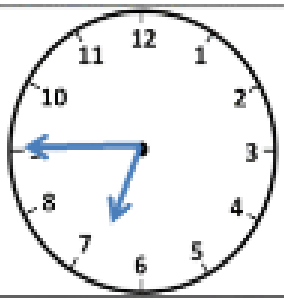